Q1.

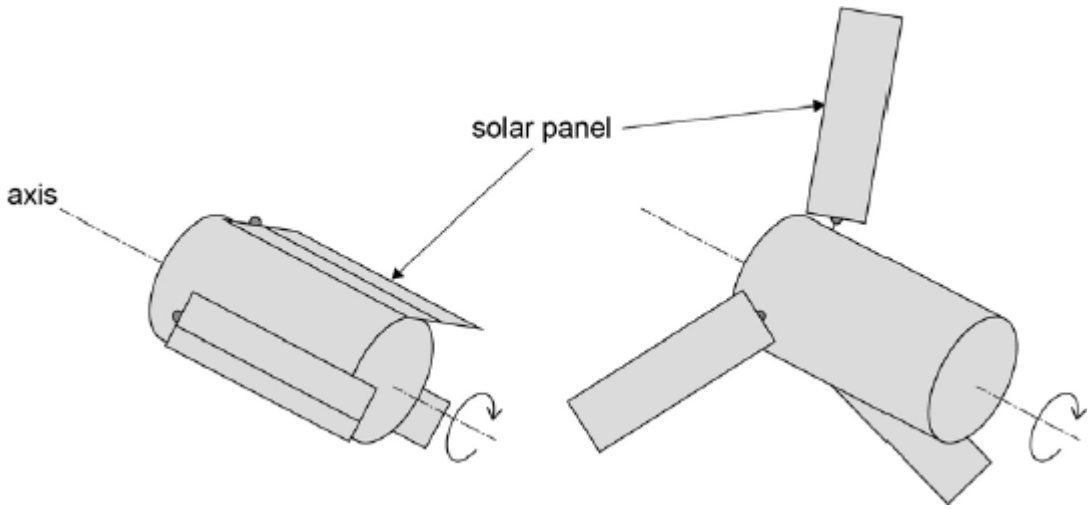

Figure 1 **Figure 2**

Figure 1 shows a satellite with three solar panels folded in close to the satellite's axis for the journey into space in the hold of a cargo space craft.

Just before it is released into space, the satellite is spun to rotate at 5.2 rad s^{-1}. Once released, the solar panels are extended as shown in **Figure 2**.

moment of inertia of the satellite about its axis with panels folded = 110 kg m^2

moment of inertia of the satellite about its axis with panels extended = 230 kg m^2

(a) State the law of conservation of angular momentum.

.....

.....

.....

(1)

(b) The total mass of the satellite is 390 kg and the solar panels each have a mass of 16 kg.

State what is meant by moment of inertia and explain why extending the solar panels changes the moment of inertia of the satellite by a large factor.

.....

.....

.....

(3)

(c) Calculate the angular momentum of the satellite when it is rotating at 5.2 rad s^{-1} with the solar panels folded. State an appropriate unit for your answer.

angular momentum = ... unit .....

(2)

(d) Calculate the angular speed of the satellite after the solar panels have been fully extended.

angular speed = ...rad s^{-1}

(2)
(Total 8 marks)

Q2.

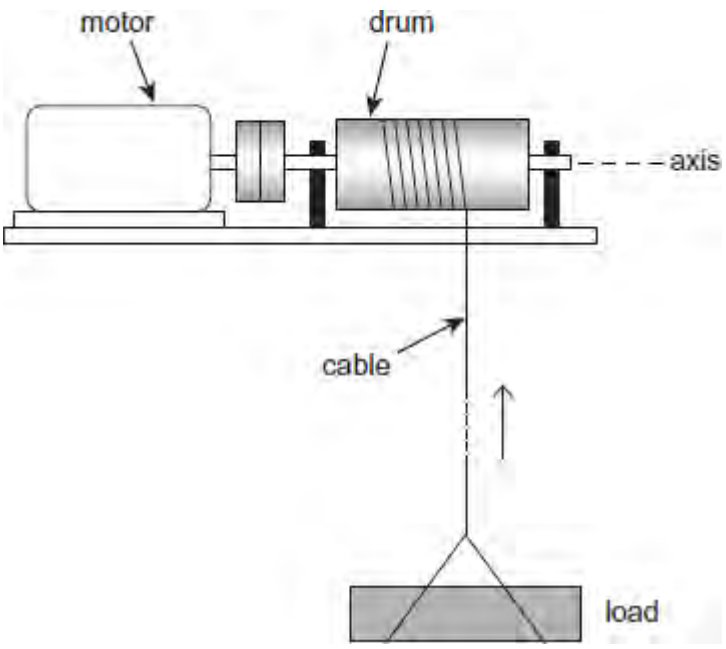

The following figure shows a motor-driven winch for raising loads on a building site. As the motor turns the cable is wound around the drum, raising the load.

The drum, axle and other rotating parts have a moment of inertia about the axis of rotation of 7.4 kg m^2, and the mass of the load is 85 kg. The drum has a radius of 0.088 m.

The load is accelerated uniformly from rest to a speed of 2.2 m s^{-1}. When it is accelerating it rises through a height of 3.5 m. It then continues at the constant speed of 2.2 m s^{-1}.

(a) Show that the drum turns through 40 rad as the load accelerates.

(1)

(b) Calculate the angular speed of the drum when the load is moving at 2.2 m s^{-1}.

angular speed ..... rad s^{-1}

(1)

(c) (i) Show that for the time that the load is accelerating the total increase in energy of the load and the rotating parts is about 5400 J.

(3)

(ii) A constant frictional torque of 5.2 N m acts at the bearings of the winch.

Calculate the total work done by the motor to accelerate the load.

Give your answer to an appropriate number of significant figures.

total work done ..... J

(3)

(d) Calculate the **maximum** power developed by the motor.

maximum power ..... W

(2)
(Total 10 marks)

Q3.

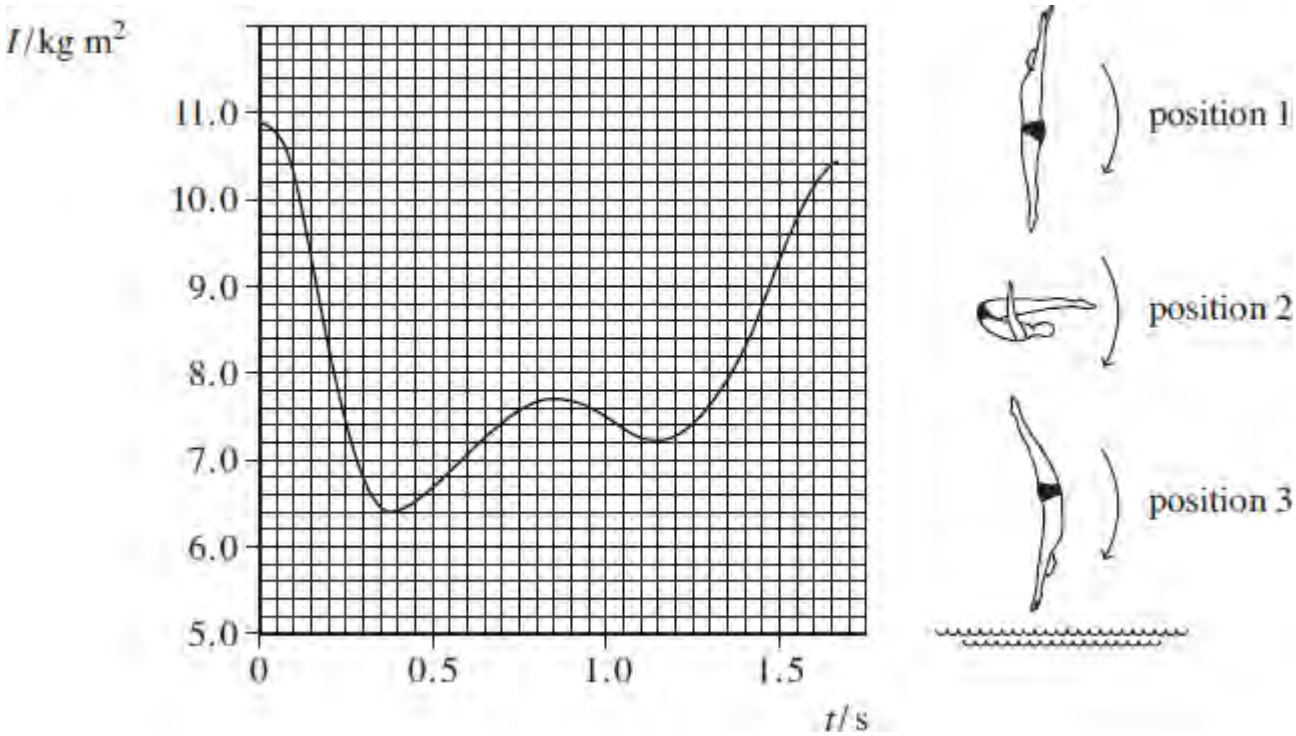

The graph below shows how the moment of inertia *I* of a diver performing a reverse dive varies with time *t* from just after he has left the springboard until he enters the water.

The diver starts with his arms extended above his head (position 1), and then brings his legs towards his chest as he rotates (position 2). After somersaulting in mid-air, he extends his arms and legs before entering the water (position 3).

(a) Explain how moving the legs towards the chest causes the moment of inertia of the diver about the axis of rotation to decrease.

.....

.....

.....

.....

.....

.....

(2)

(b) (i) Explain in terms of angular momentum why the angular velocity of the diver varies during the dive.

.....

.....

.....

.....

.....

(2)

(ii) Describe how the angular velocity of the diver varies throughout the dive.

.....

.....

.....

.....

(1)

(c) At time $t = 0$ the angular velocity of the diver is 4.4 rad s^{-1} and his moment of inertia about the axis of rotation is 10.9 kg m^2.

With reference to the graph above calculate the maximum angular velocity of the diver during the dive.

angular velocity ..... rad s^{-1}

(3)
(Total 8 marks)